3.1/3.4 Re-Teach Worksheet

Name _____

Intermediate Algebra

3.1	***I can demonstrate understanding about exponential functions and compare situations and equations for exponential functions to those for linear functions.***
3.4	***I can demonstrate understanding of the significant features of a graph of an exponential function and their relationship to real-world situations.***

For each of the following problems identify the type of change as linear or exponential. Explain your reasoning.

1)

x	y
1	64
2	16
3	4
4	1
5	0.25

Circle One:
Linear / Exponential

Reasoning:

2)

x	y
-2	16
-1	19
0	22
1	25
2	28

Circle One:
Linear / Exponential

Reasoning:

3) $y = -\frac{5}{7}x - 4$

Circle One: Linear / Exponential

Reasoning:

4) $y = (\frac{1}{3})^x - 8$

Circle One: Linear / Exponential

Reasoning:

5) $f(x) = 7(6)^x + 2$

Circle One: Linear/Exponential

Reasoning:

6) Each term in a sequence is exactly five greater than the previous term.

Circle One: Linear / Exponential

Reasoning:

7) Your brand new car loses 15% of its value each year.

Circle One: Linear / Exponential

Reasoning:

3.1/3.4 Re-Teach Worksheet

Name _____

Intermediate Algebra

Given the following tables, create one linear and one exponential function. Justify your reasoning.

8) Linear Function:

x	y
-1	8
0	
1	
2	20

Explain:

9) Exponential Function:

x	y
4	3
6	
8	
10	24

Explain:

10)

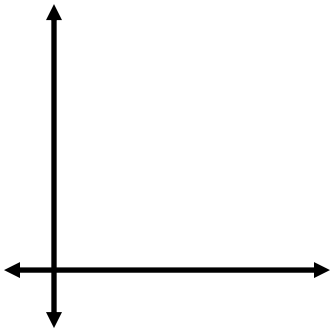

Draw a function that is linear.

11)

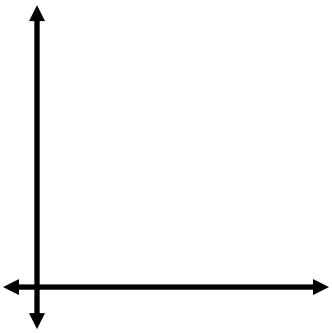

Draw a function that shows exponential growth.

12)

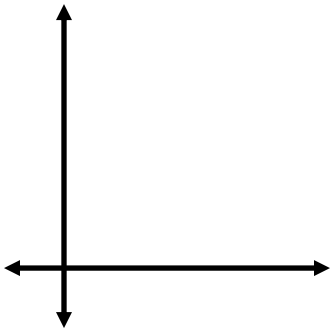

Draw a function that shows exponential decay.

13.

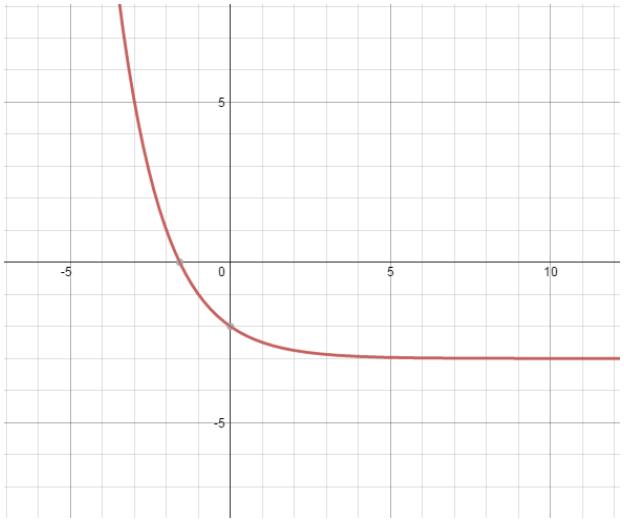

To the right is the graph of the function $f(x) = .5^x - 3$. Draw and label the asymptote on the graph and identify the domain and range.

Domain:_____

Range:_____

Asymptote:_____

3.1/3.4 Re-Teach Worksheet Name _____

Intermediate Algebra